Wie viel von der Pizza ist noch übrig ?

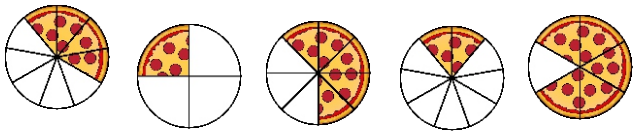

Bilder: DazzlinClipss

Nenne die Bruchzahl.

www.mathemonsterchen.de

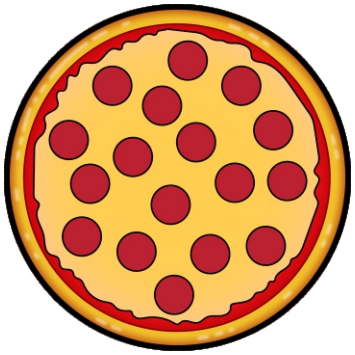

www.mathemonsterchen.de

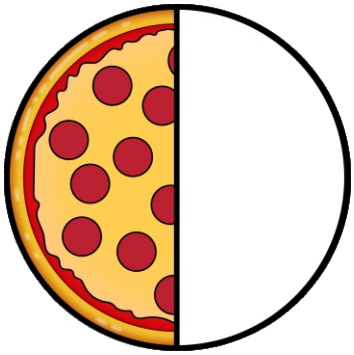

www.mathemonsterchen.de

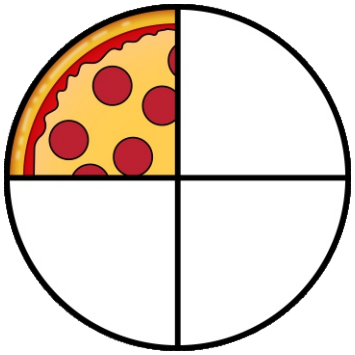

www.mathemonsterchen.de

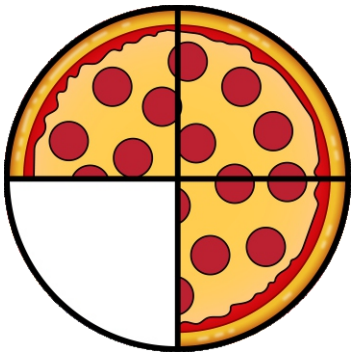

www.mathemonsterchen.de

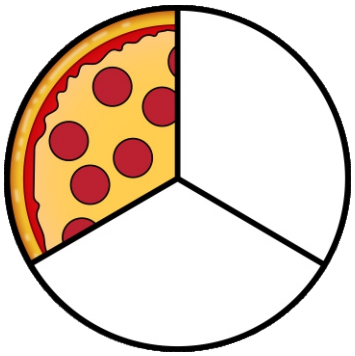

www.mathemonsterchen.de

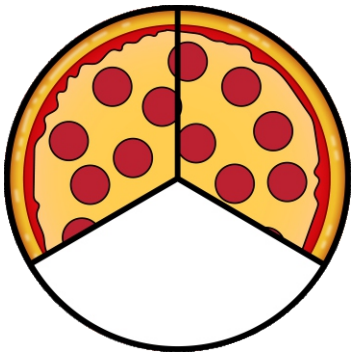

www.mathemonsterchen.de

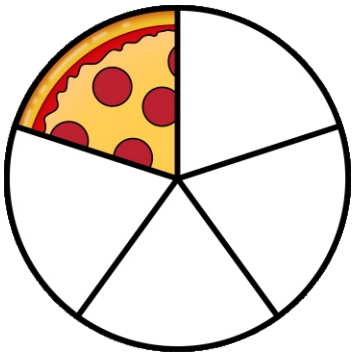

www.mathemonsterchen.de

1

—

$\frac{1}{4}$

$\frac{1}{2}$

$\frac{1}{3}$

$\frac{3}{4}$

$\frac{1}{5}$

$\frac{2}{3}$

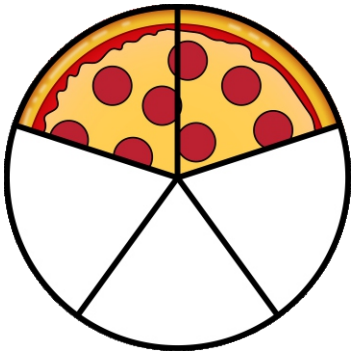

www.mathemonsterchen.de

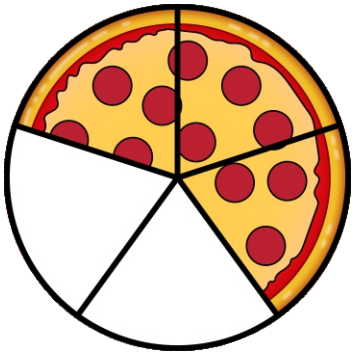

www.mathemonsterchen.de

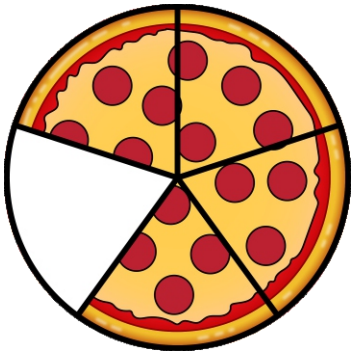

www.mathemonsterchen.de

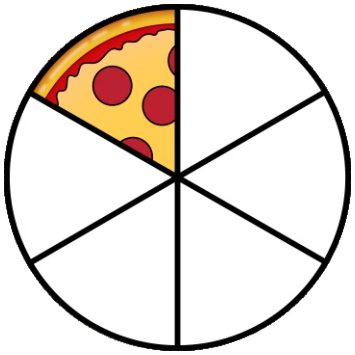

www.mathemonsterchen.de

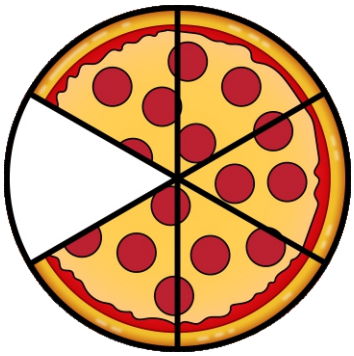

www.mathemonsterchen.de

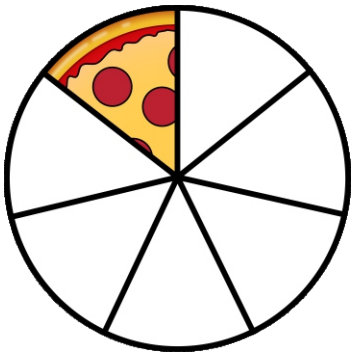

www.mathemonsterchen.de

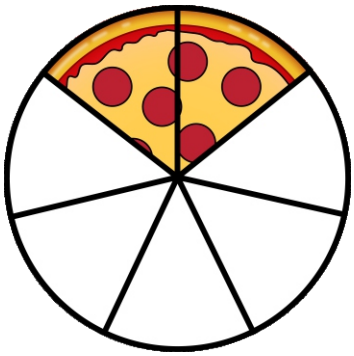

www.mathemonsterchen.de

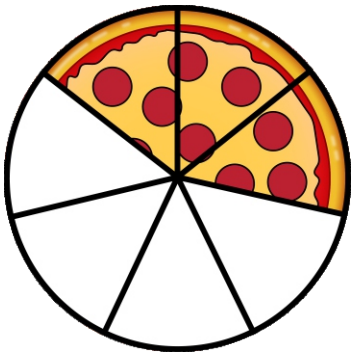

www.mathemonsterchen.de

$\frac{3}{5}$

$\frac{2}{5}$

$\frac{1}{6}$

$\frac{4}{5}$

$\frac{1}{7}$

$\frac{5}{6}$

$\frac{3}{7}$

$\frac{2}{7}$

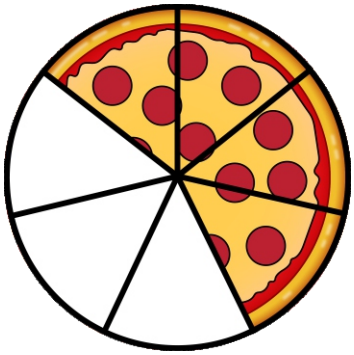

www.mathemonsterchen.de

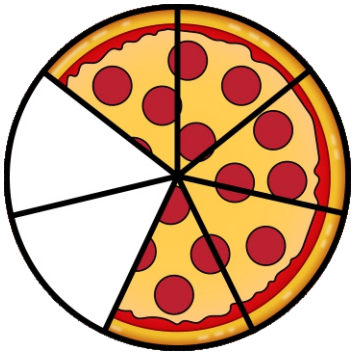

www.mathemonsterchen.de

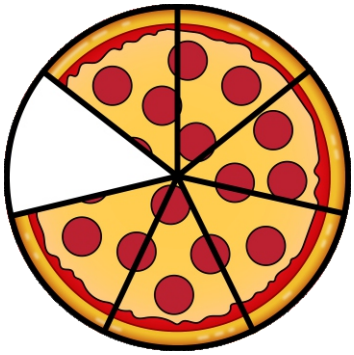

www.mathemonsterchen.de

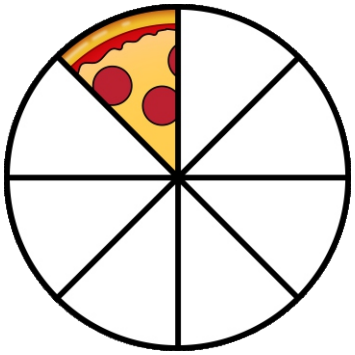

www.mathemonsterchen.de

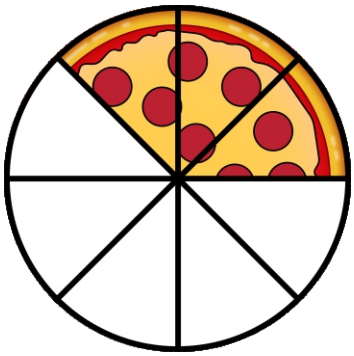

www.mathemonsterchen.de

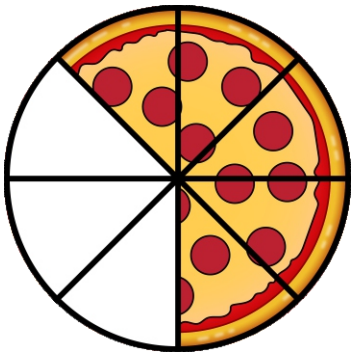

www.mathemonsterchen.de

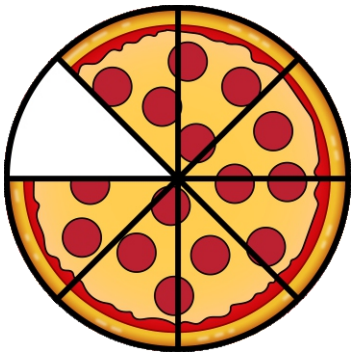

www.mathemonsterchen.de

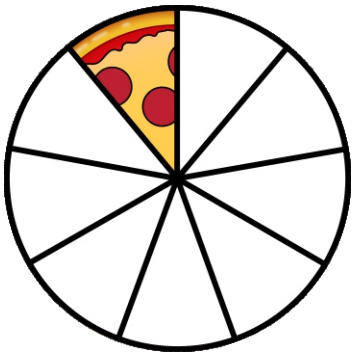

www.mathemonsterchen.de

$\frac{5}{7}$

$\frac{4}{7}$

$\frac{1}{8}$

$\frac{6}{7}$

$\frac{5}{8}$

$\frac{3}{8}$

$\frac{1}{9}$

$\frac{7}{8}$

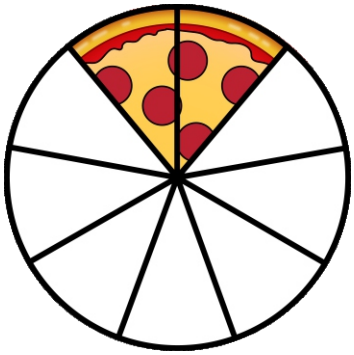

www.mathemonsterchen.de

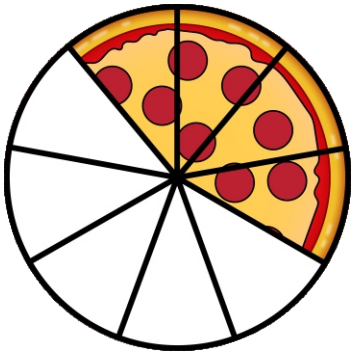

www.mathemonsterchen.de

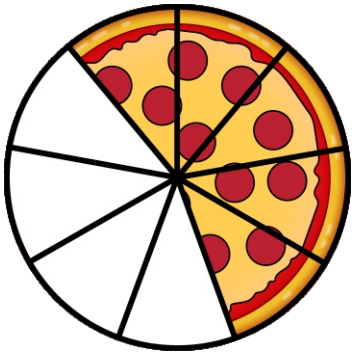

www.mathemonsterchen.de

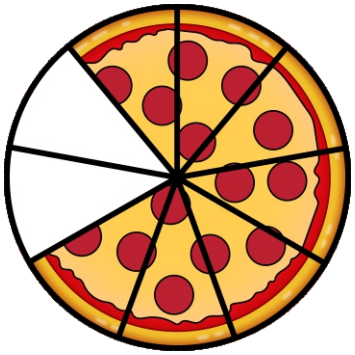

www.mathemonsterchen.de

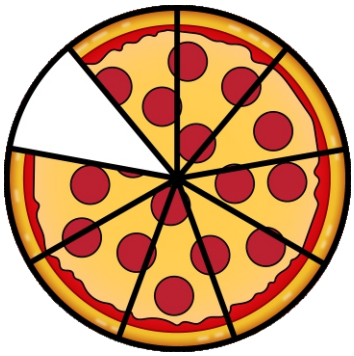

www.mathemonsterchen.de

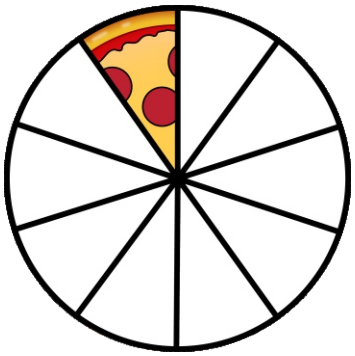

www.mathemonsterchen.de

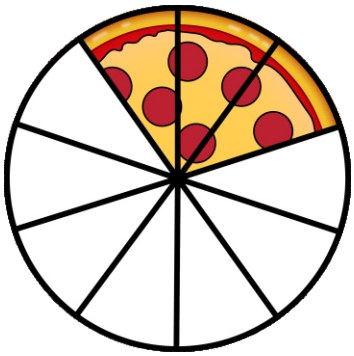

www.mathemonsterchen.de

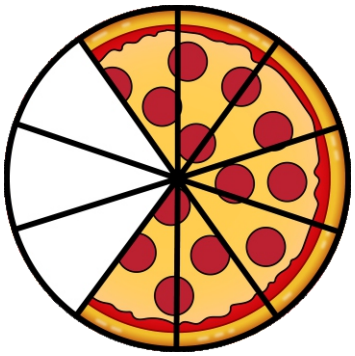

www.mathemonsterchen.de

$\frac{4}{9}$

$\frac{2}{9}$

$\frac{7}{9}$

$\frac{5}{9}$

$\frac{1}{10}$

$\frac{8}{9}$

$\frac{7}{10}$

$\frac{3}{10}$

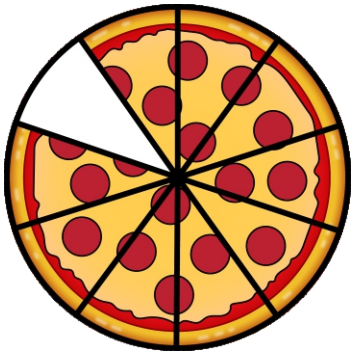

www.mathemonsterchen.de

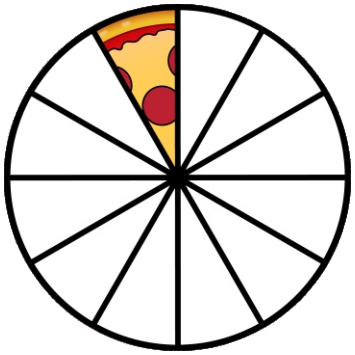

www.mathemonsterchen.de

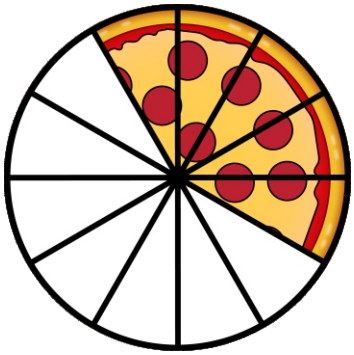

www.mathemonsterchen.de

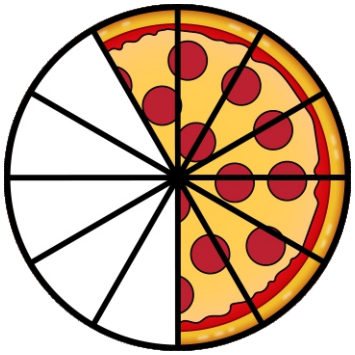

www.mathemonsterchen.de

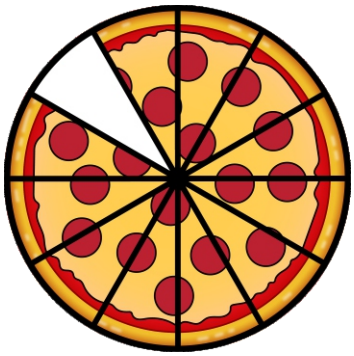

www.mathemonsterchen.de

www.mathemonsterchen.de

www.mathemonsterchen.de

www.mathemonsterchen.de

$\frac{1}{12}$

$\frac{9}{10}$

$\frac{7}{12}$

$\frac{5}{12}$

$\frac{11}{12}$