Wie viele Enten sind es ?

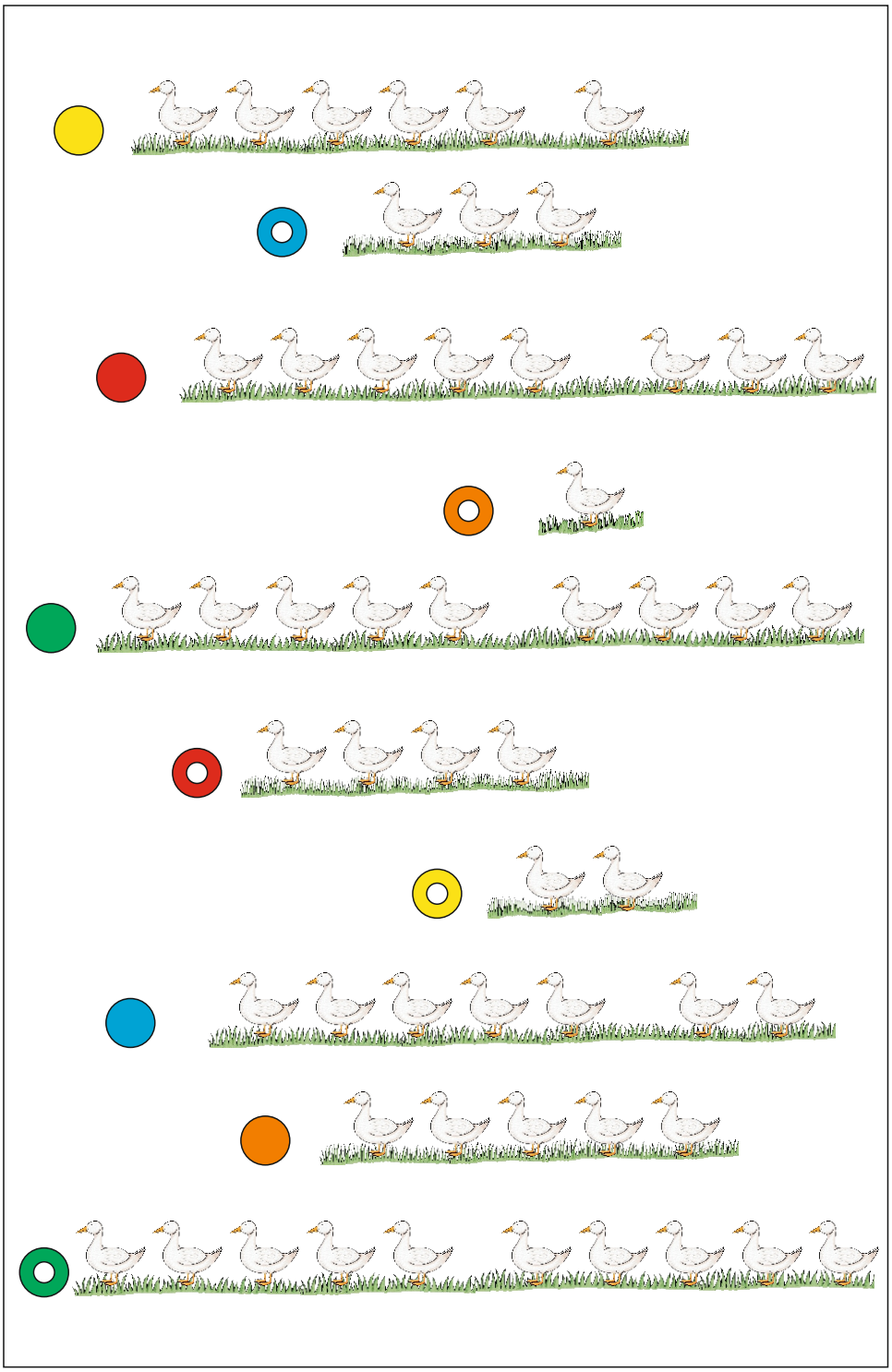

8
2
5
1
10
3
9
6
4
7

www.mathemonsterchen.de

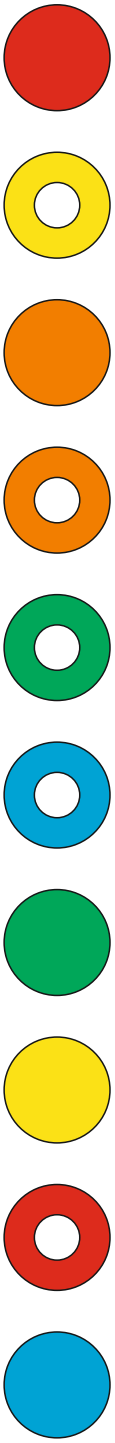

Wie viele Ziegen sind es ?

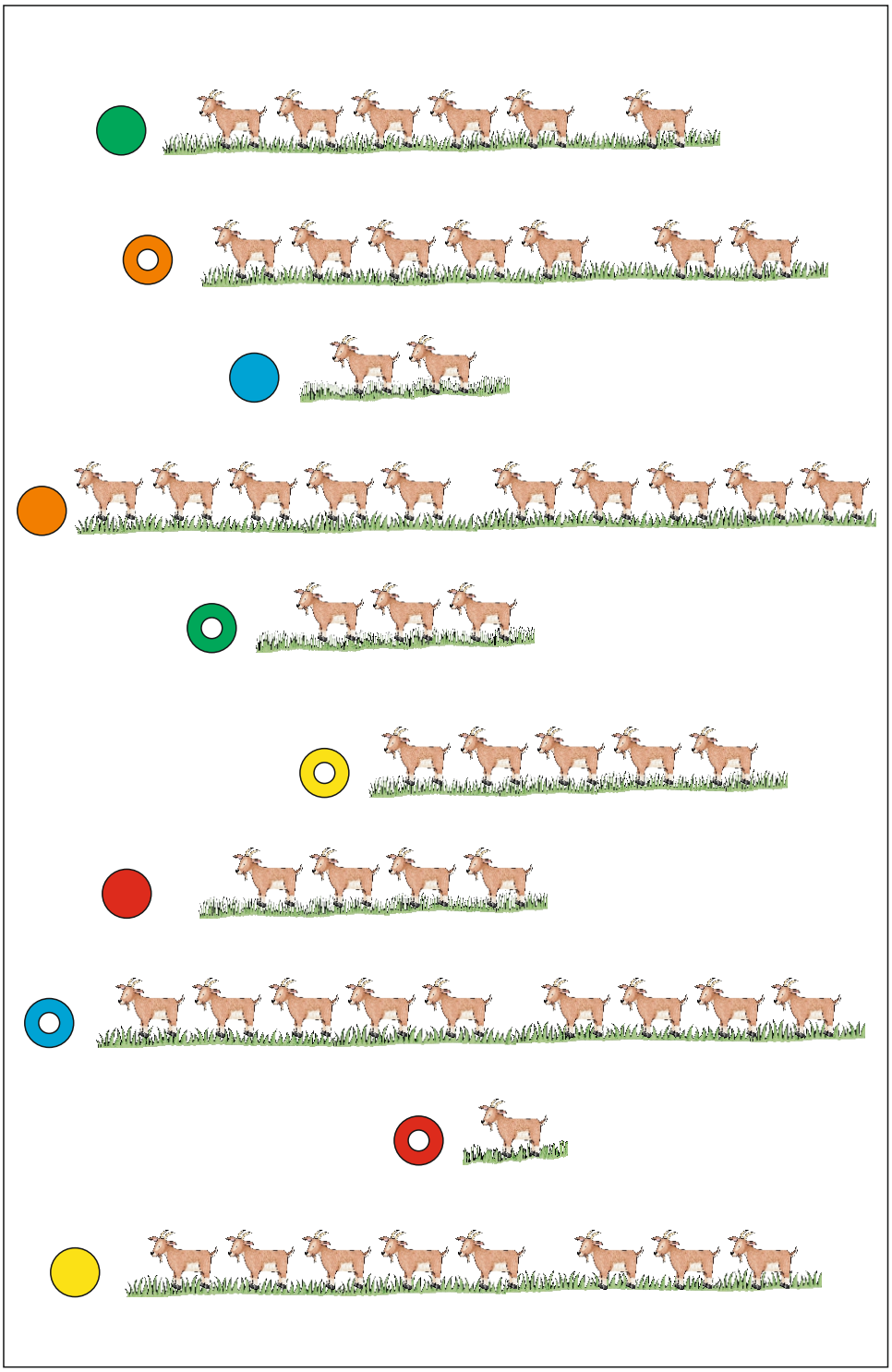

3
8
1
5
10
7
2
9
6
4

www.mathemonsterchen.de

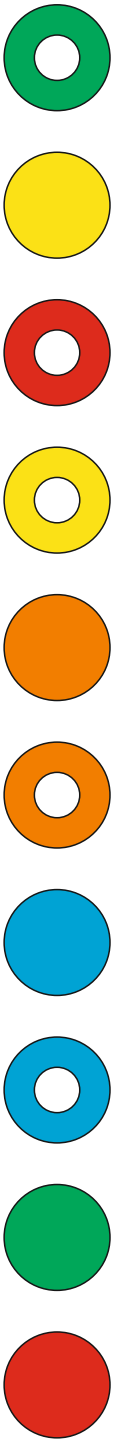

Wie viele Küken sind es ?

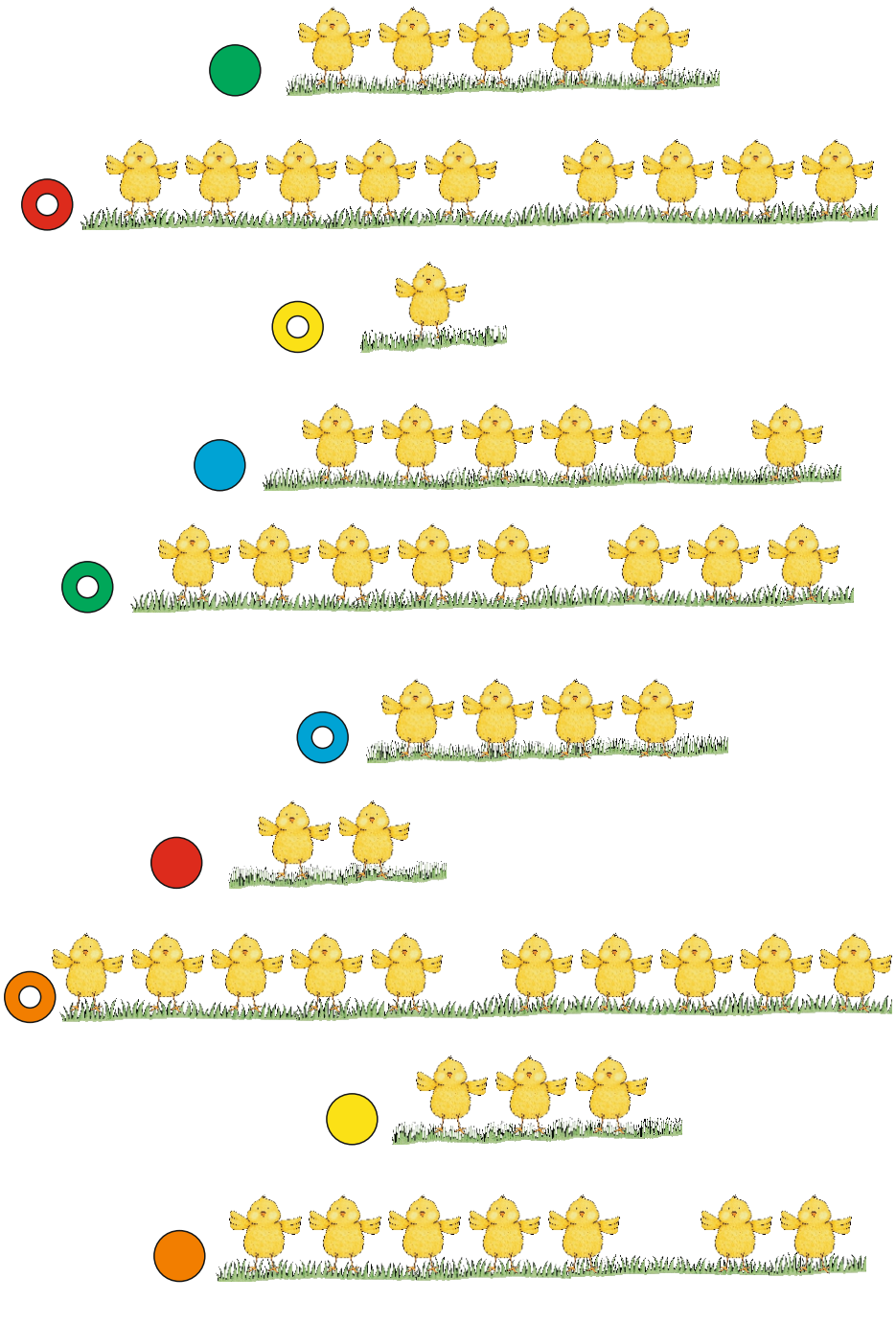

7
10
2
8
5
9
4
1
6
3

www.mathemonsterchen.de

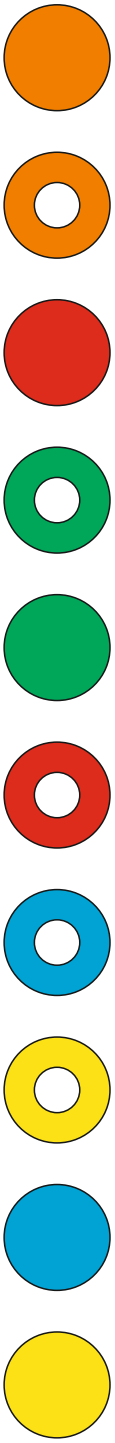

Wie viele Frösche sind es ?

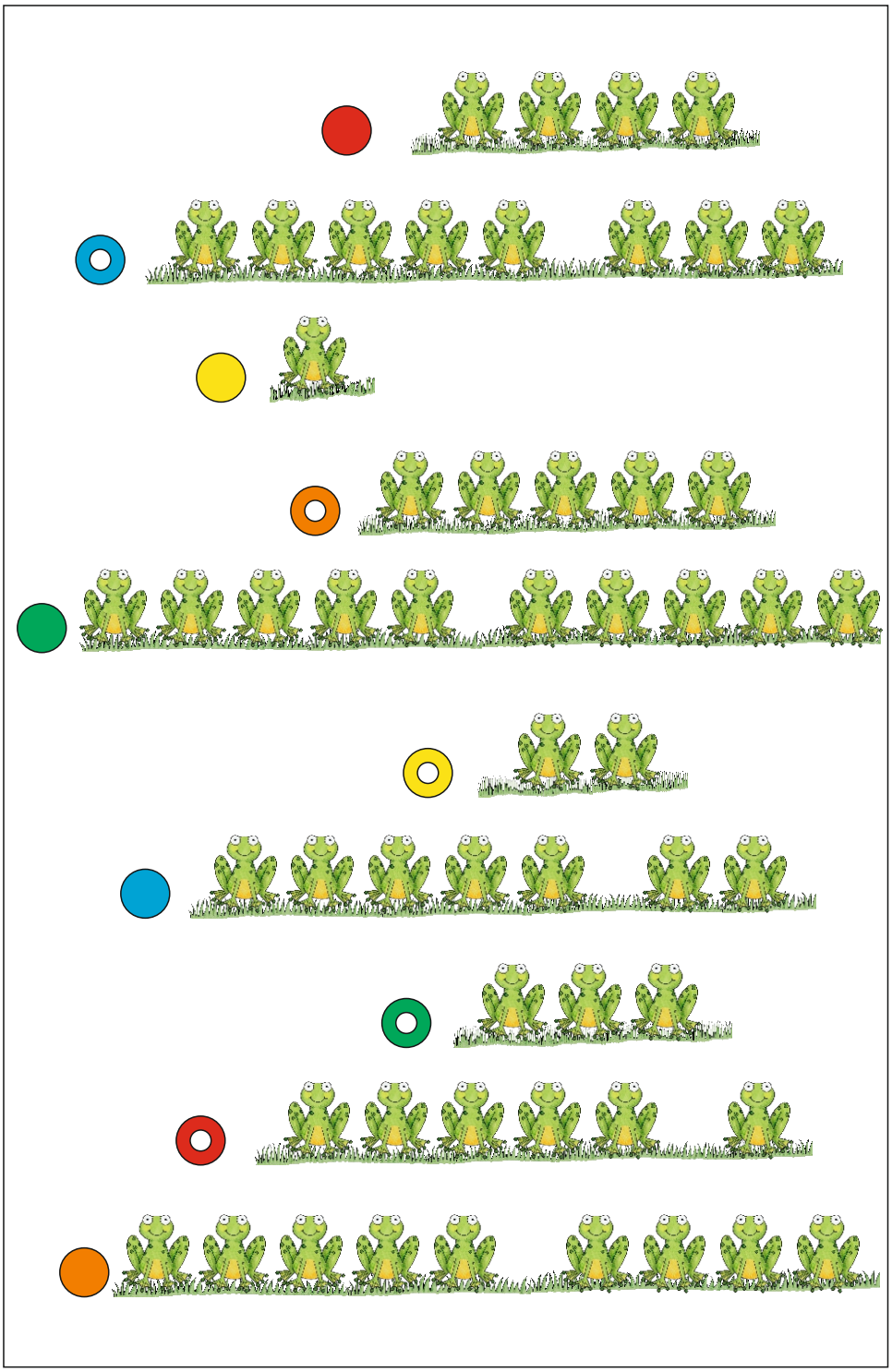

6
8
1
5
9
3
2
10
4
7

www.mathemonsterchen.de

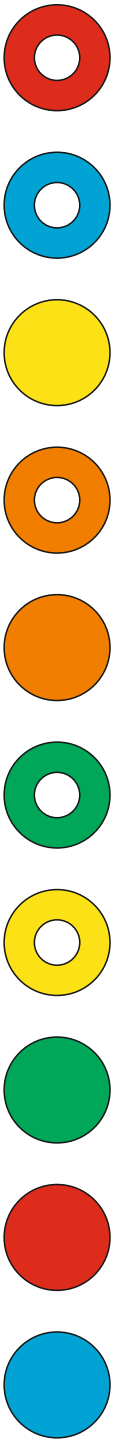

Wie viele Biber sind es ?

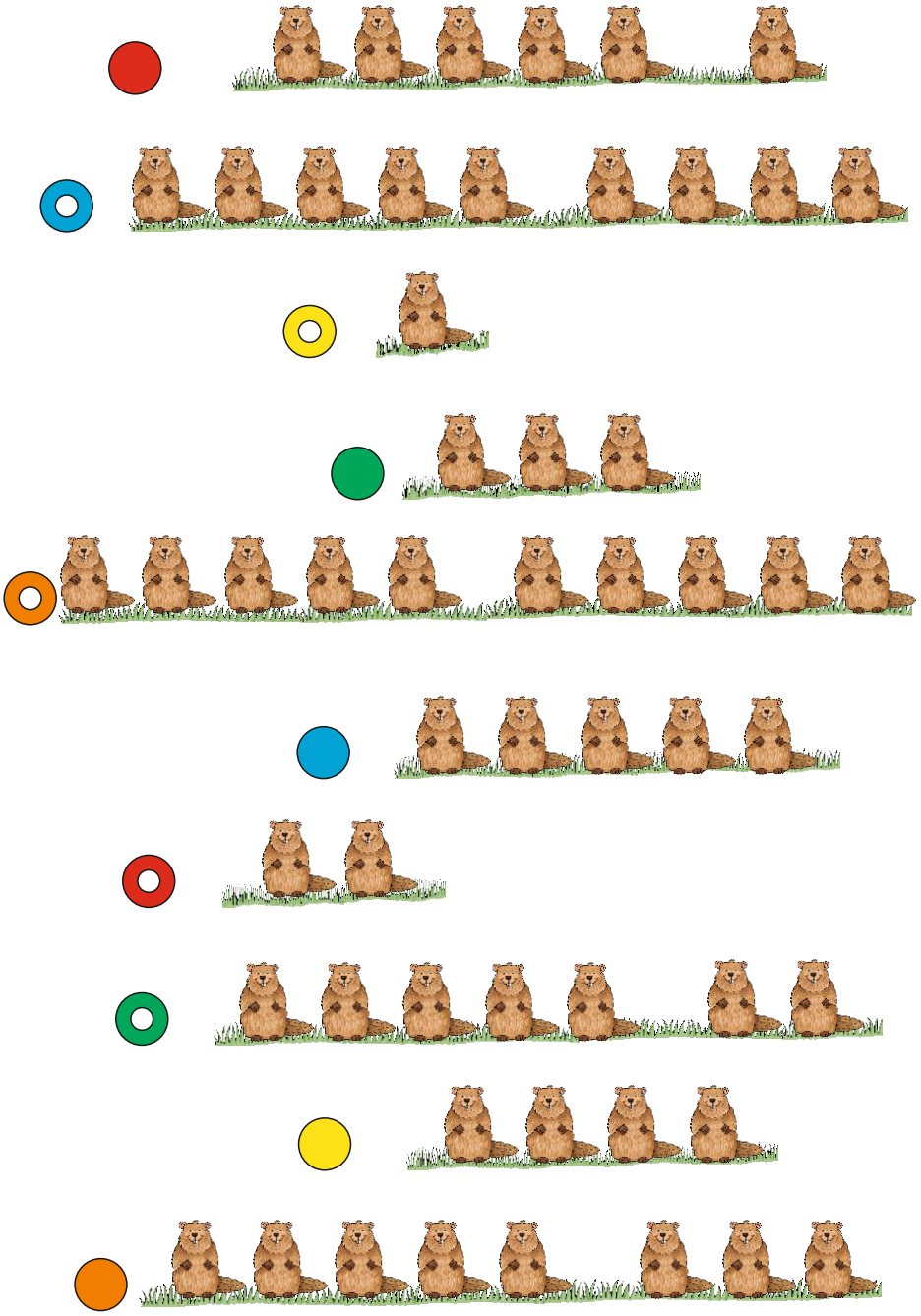

6
4
9
8
2
5
3
1
10
7

www.mathemonsterchen.de

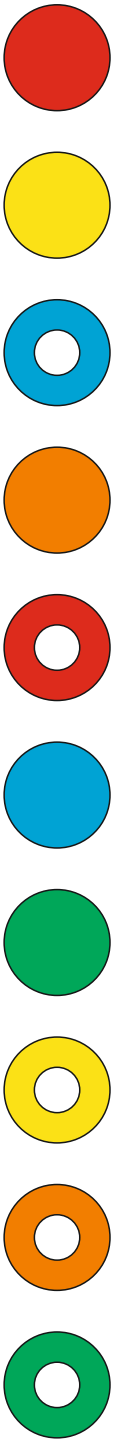

Wie viele Schafe sind es ?

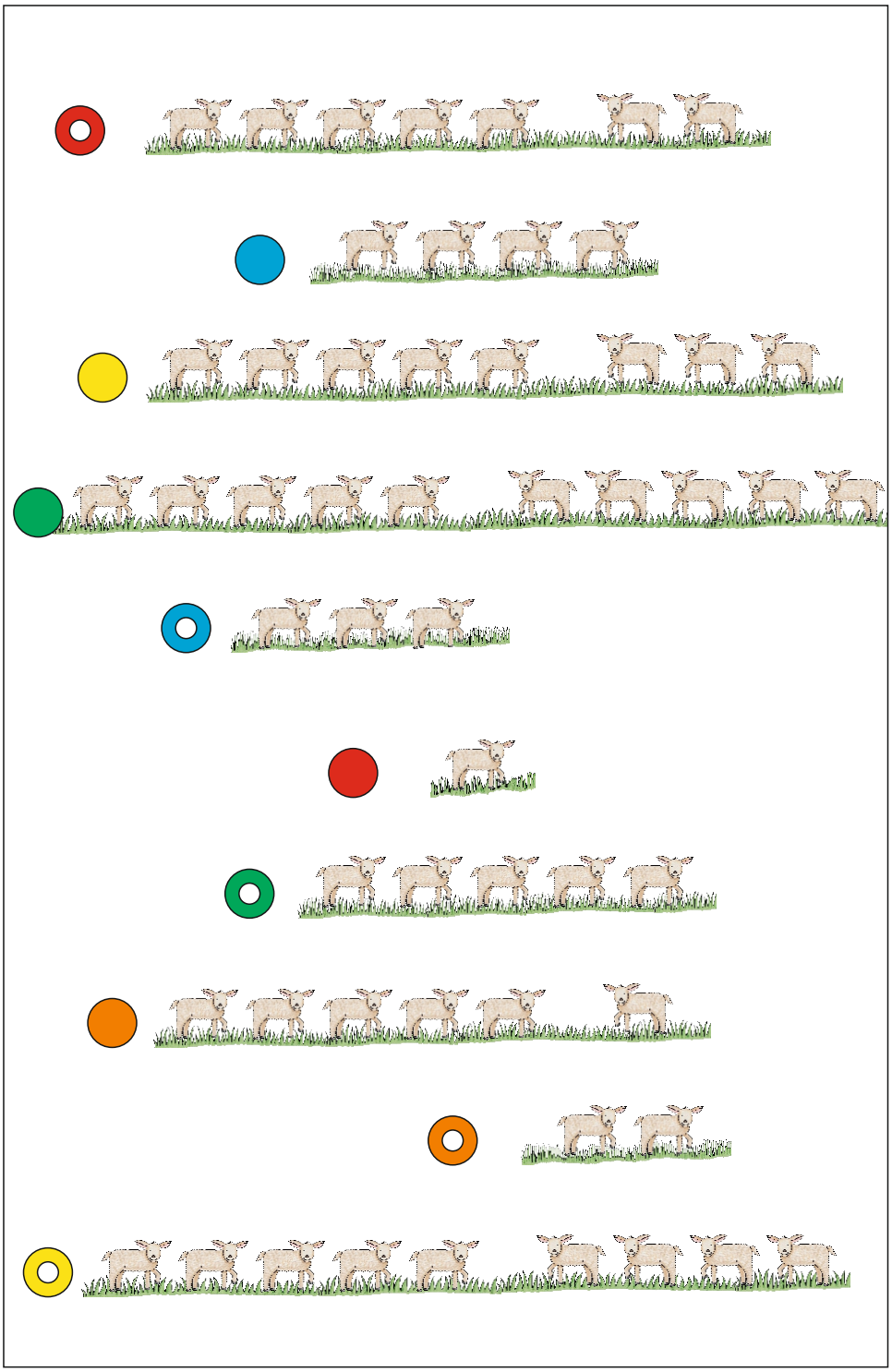

3
10
4
8
1
6
9
2
5
7

www.mathemonsterchen.de

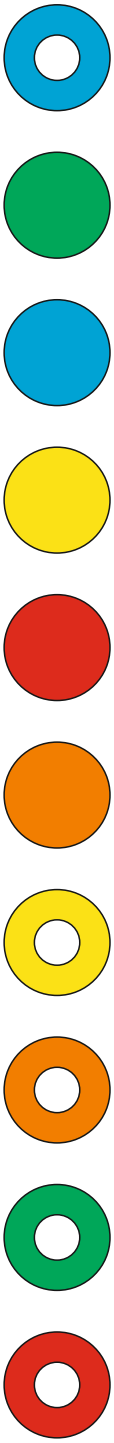