Karten für Logico Primo

Es können natürlich auch Klammern o.ä. mit den entsprechenden Farben benutzt werden.

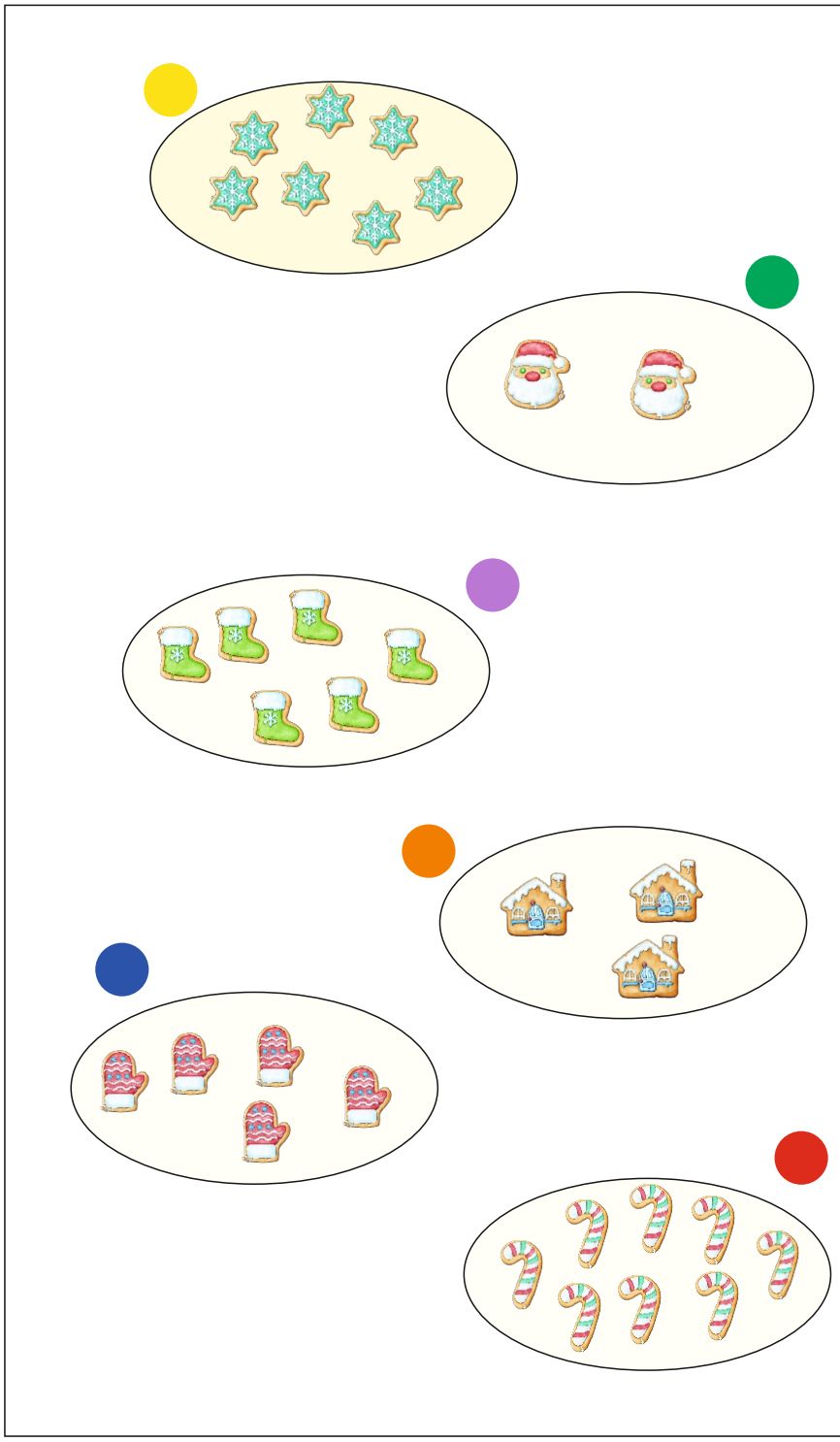

1

Wie viele Plätzchen sind es ?

3
6
5
8
2
7

www.mathemonsterchen.de

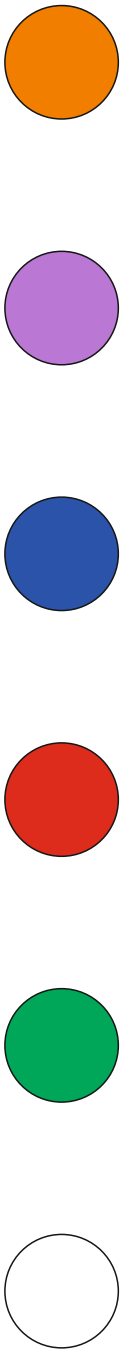

Bilder: KateHadfieldDesigns, vivastarkids, Prettygrafic und MiracleArtandDesign

2

Wie viele Plätzchen sind es ?

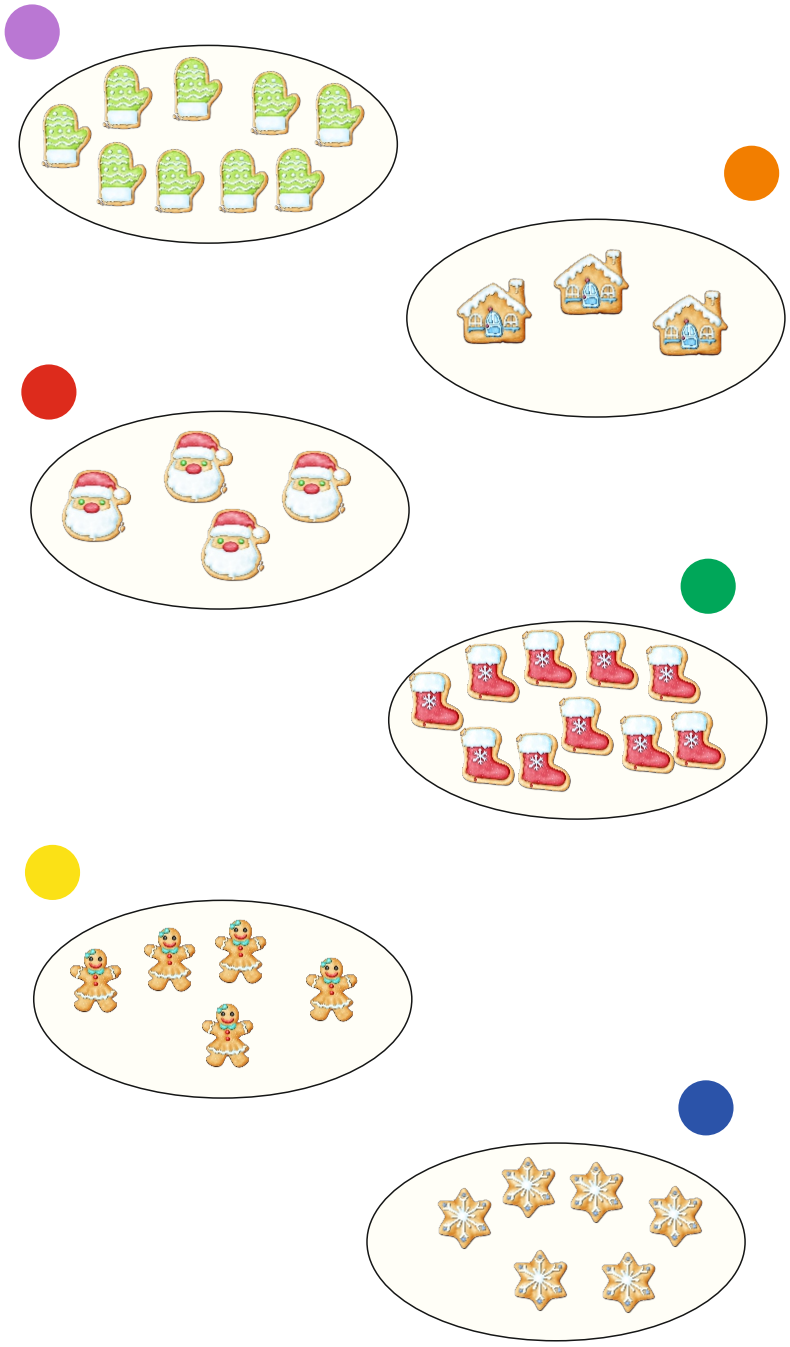

4
10
5
3
6
9

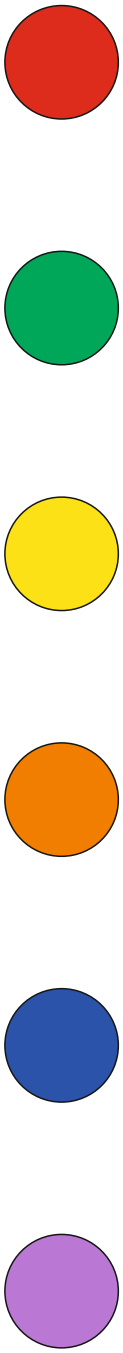

3

Wie viele Plätzchen sind es ?

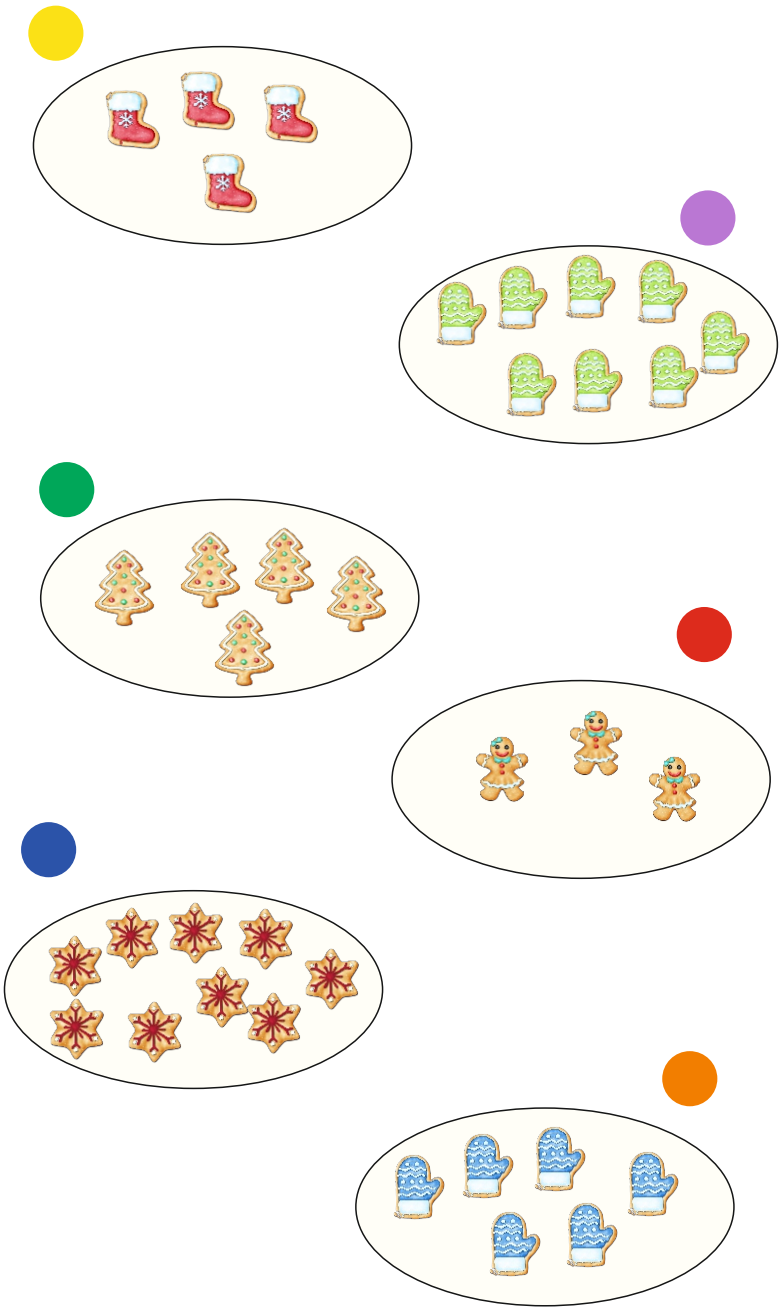

5
8
3
4
6
9

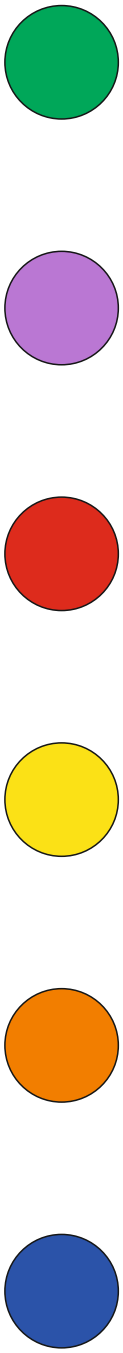

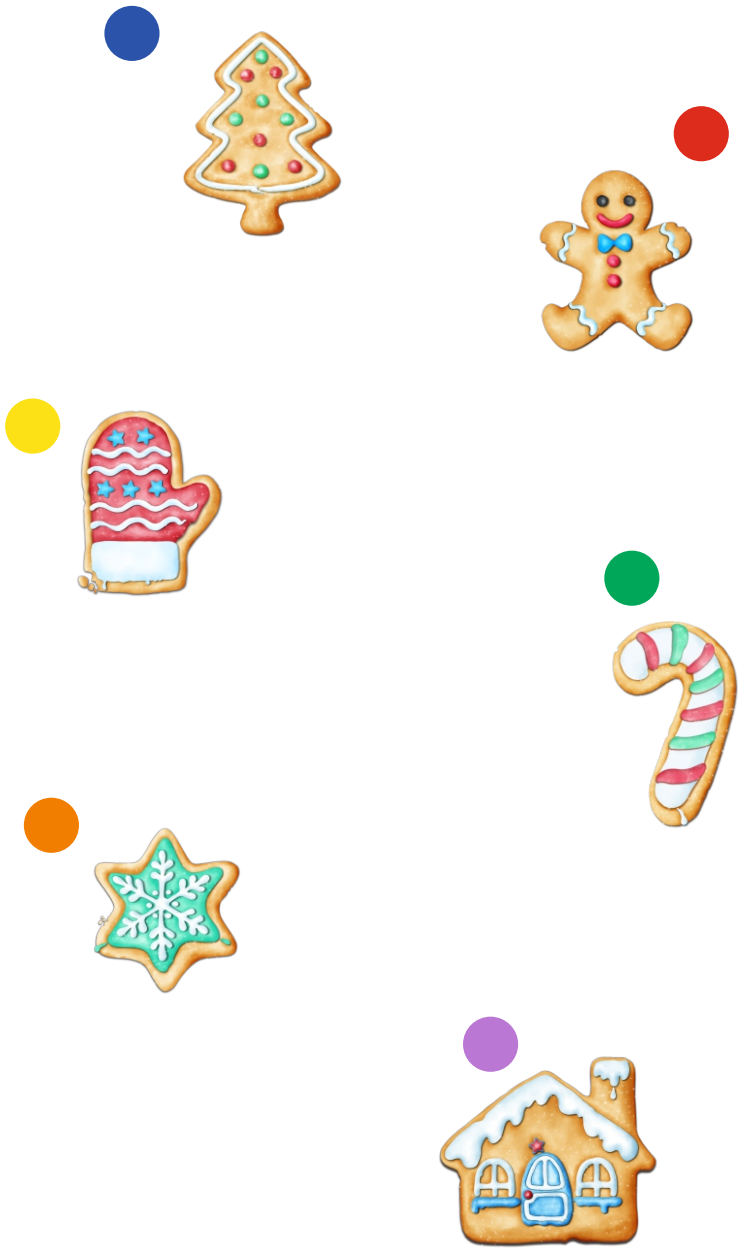

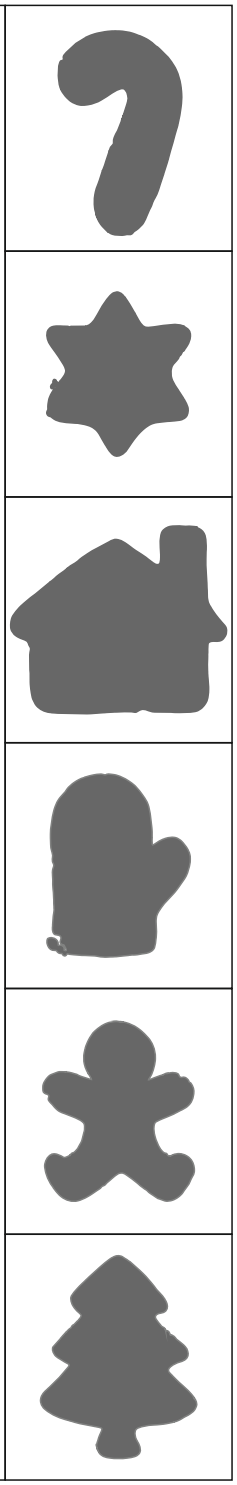

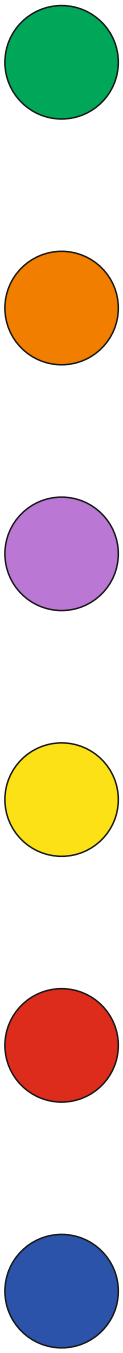

4

Schatten zuordnen

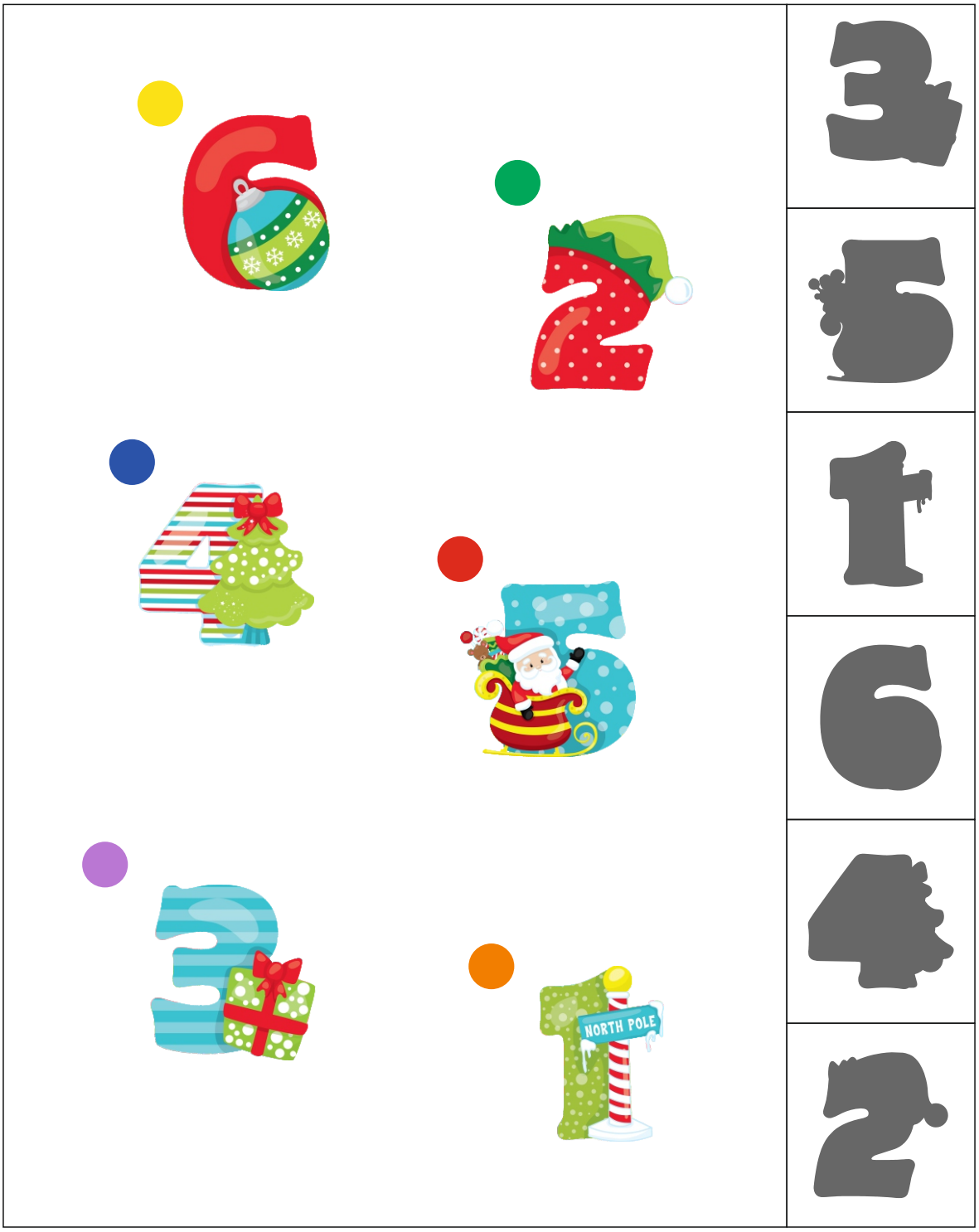

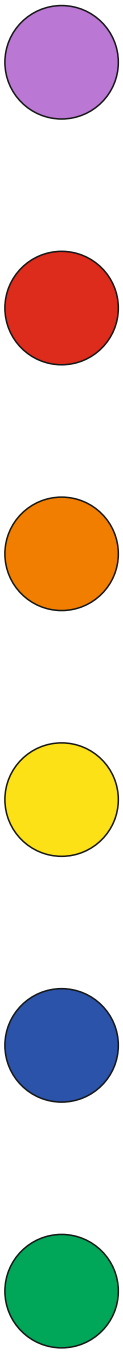

5

Schatten zuordnen

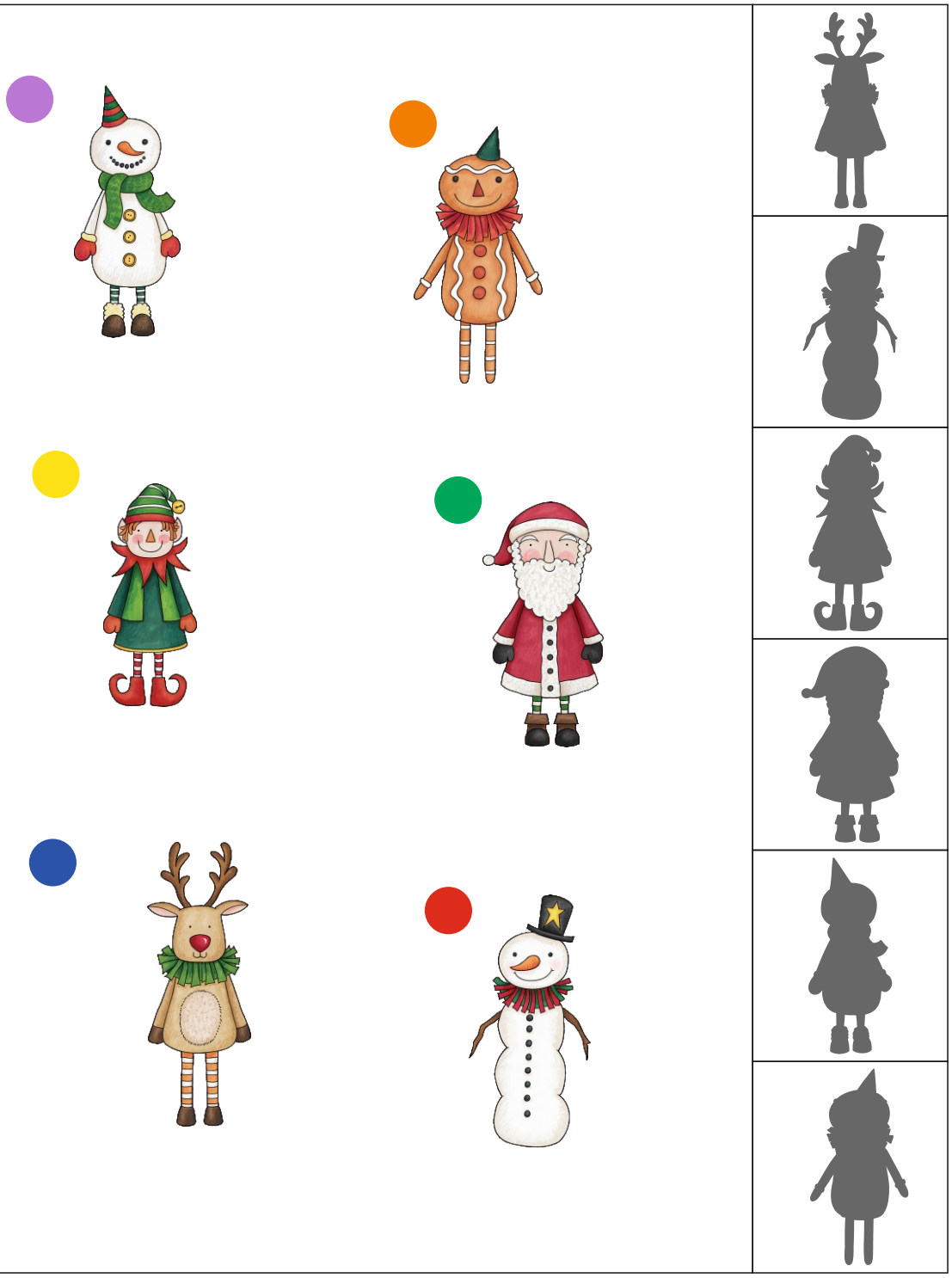

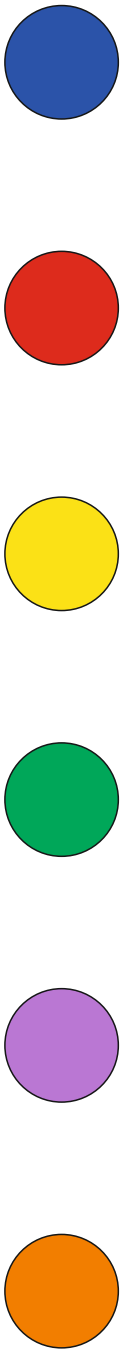

6

Schatten zuordnen

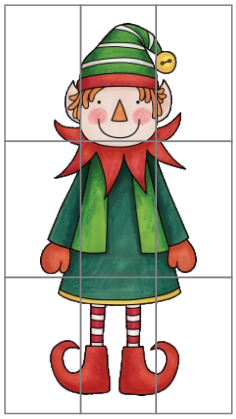

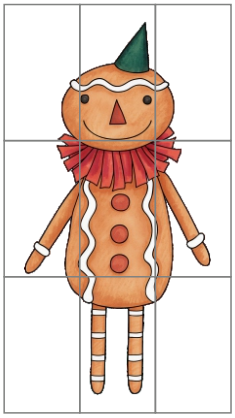

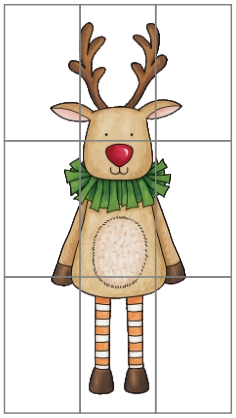

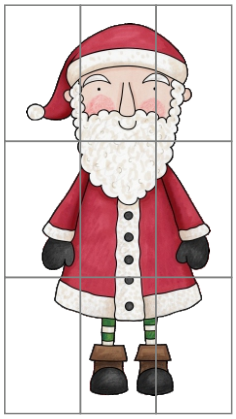

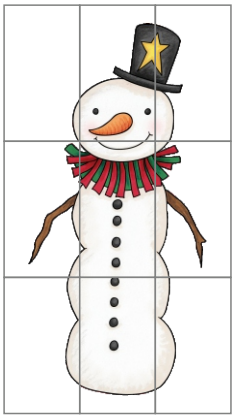

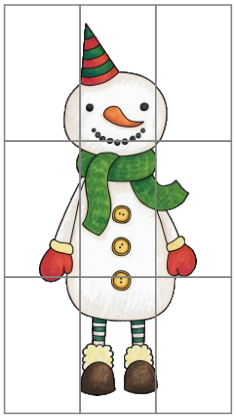

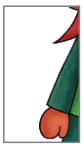

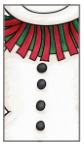

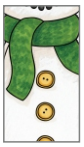

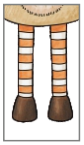

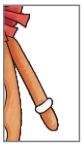

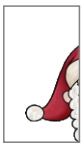

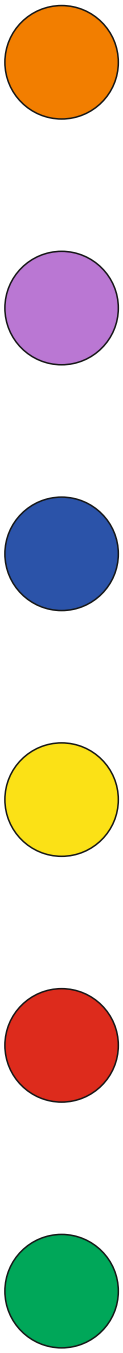

7

Wozu gehört das Teil ?

8 Wozu gehört das Teil ?

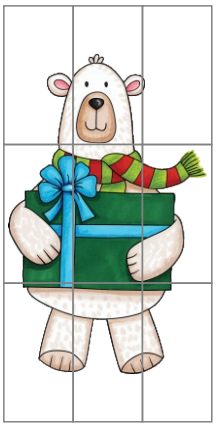

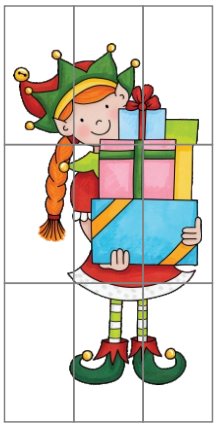

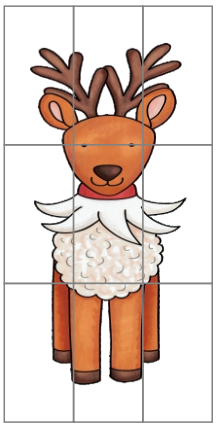

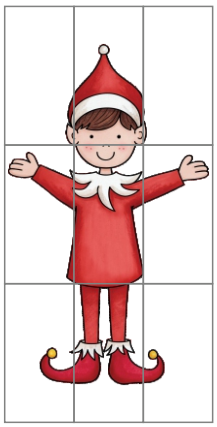

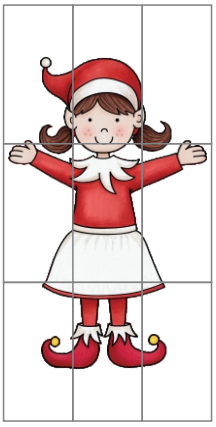

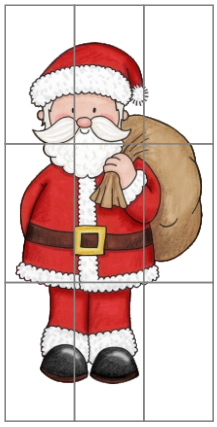

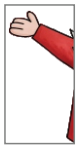

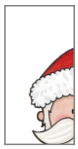

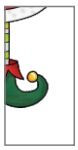

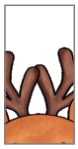

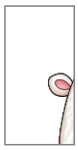

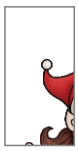

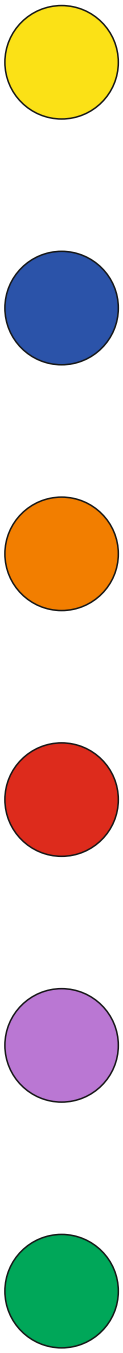

9

Wozu gehört das Teil ?

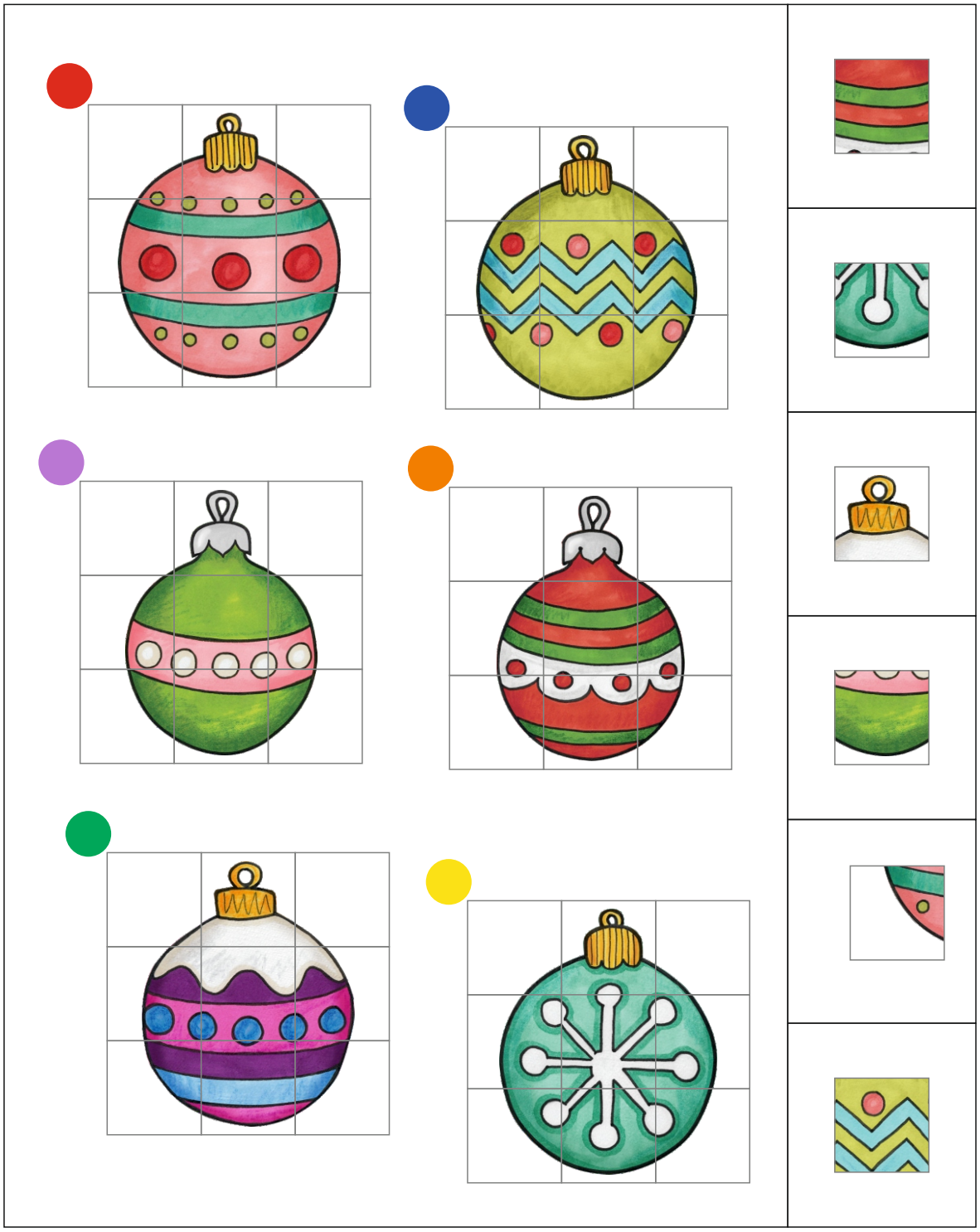

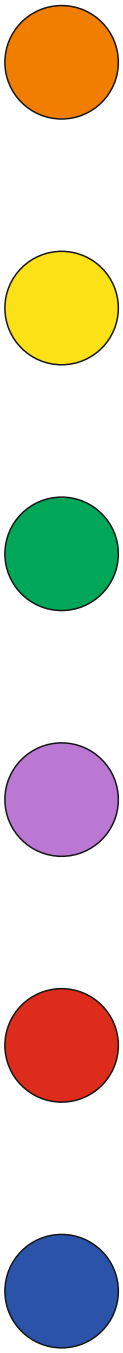

10

Was fehlt ?

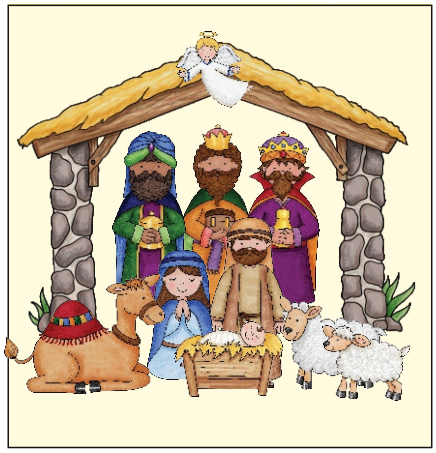

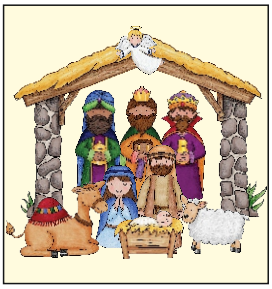

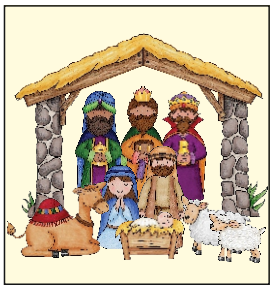

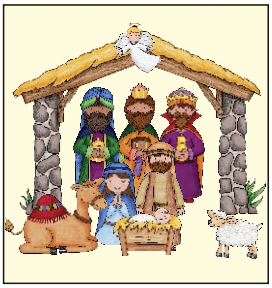

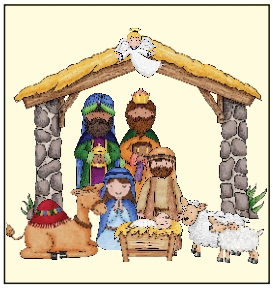

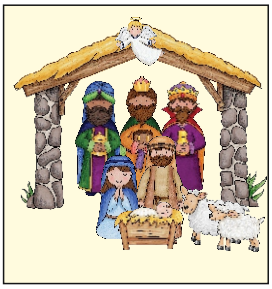

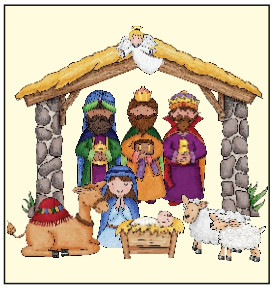

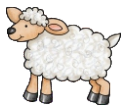

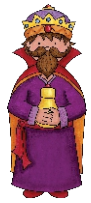

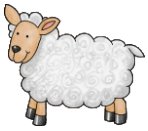

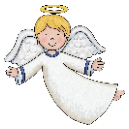

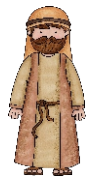

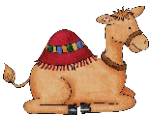

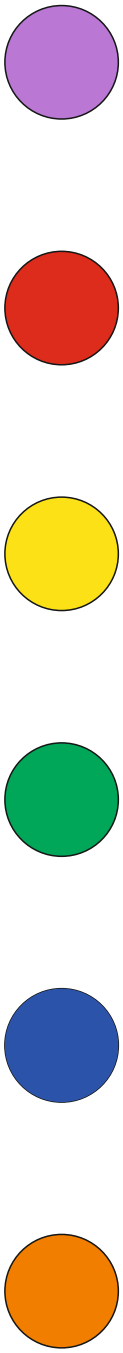

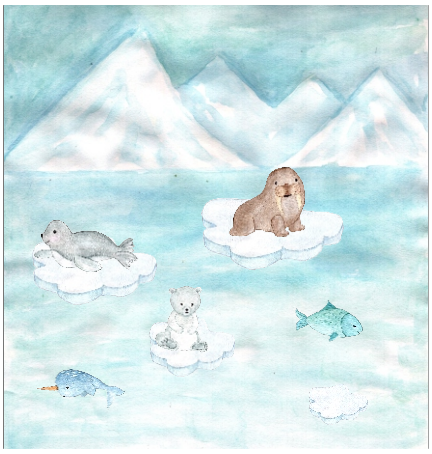

11

Was fehlt ?

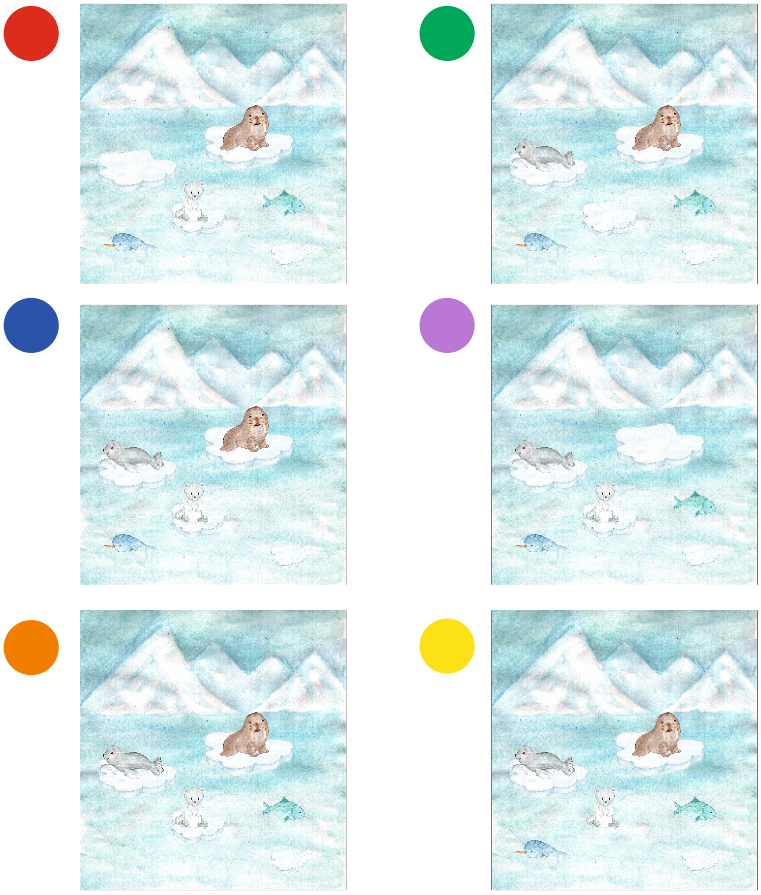

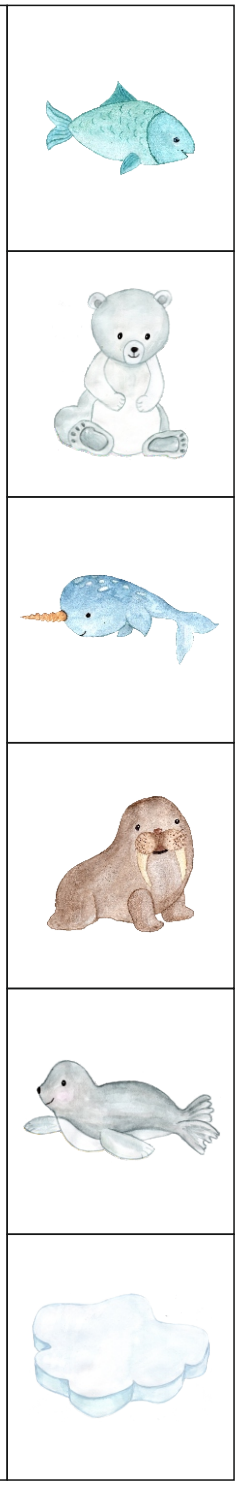

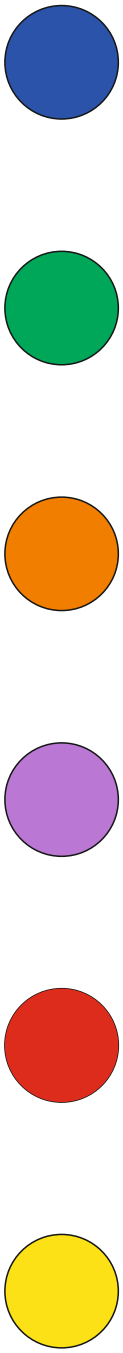

12

Was fehlt ?

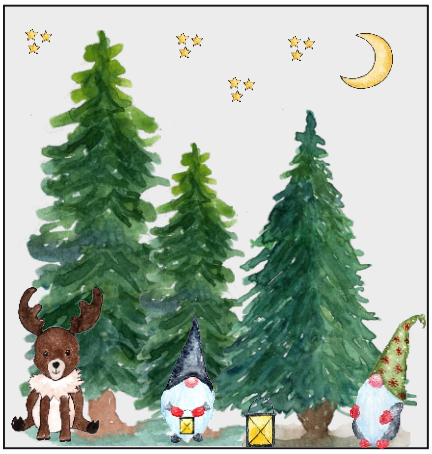

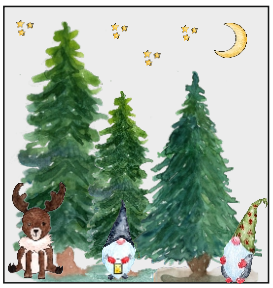

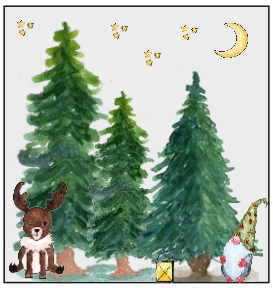

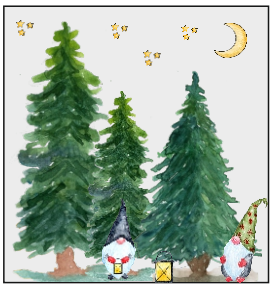

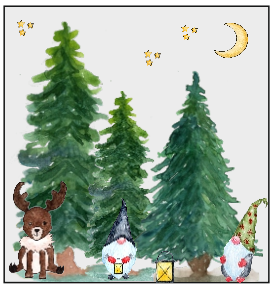

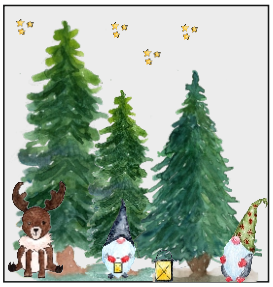

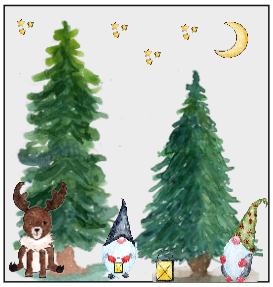

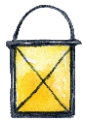

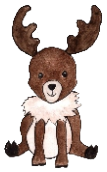

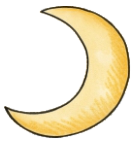

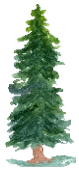

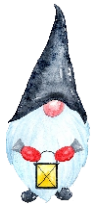

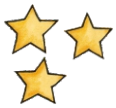

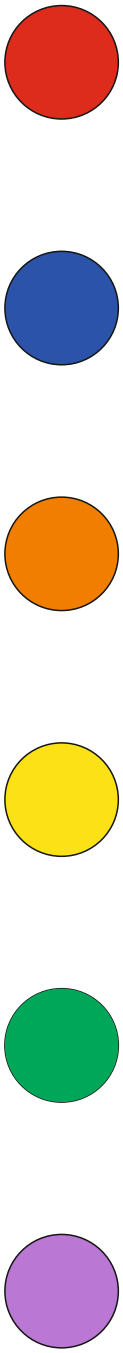