Wie viele Plätzchen sind es ?
Nenne die Malaufgabe und die Lösung.

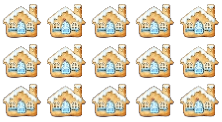

3 • 5 = 15

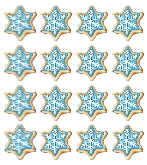

4 • 4 = 16

www.mathemonsterchen.de
Bilder: MiracleArtandDesign und Prettygrafik

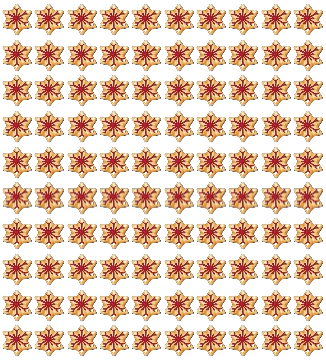

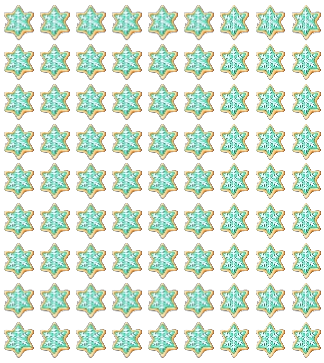

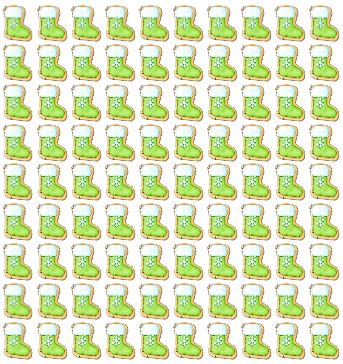

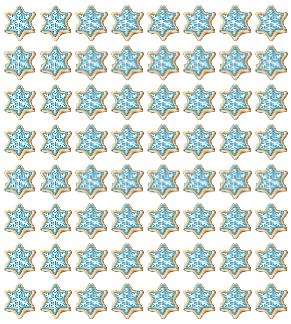

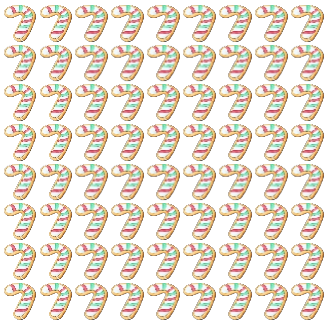

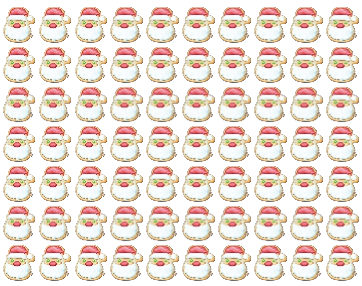

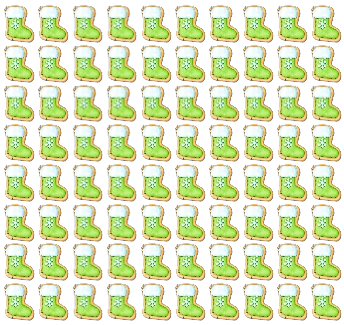

$10 \cdot 10 = 100$

$9 \cdot 10 = 90$

$9 \cdot 9 = 81$

$8 \cdot 9 = 72$

$8 \cdot 8 = 64$

$7 \cdot 10 = 70$

$8 \cdot 10 = 80$

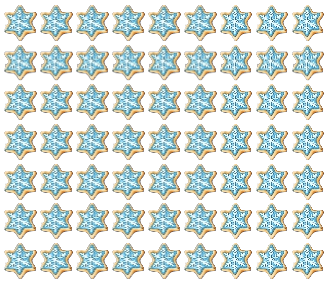

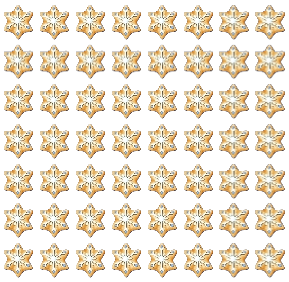

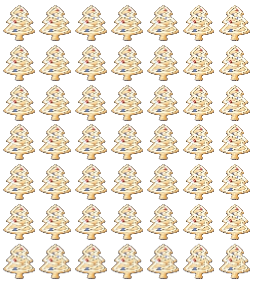

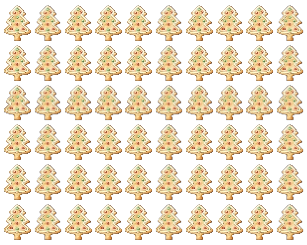

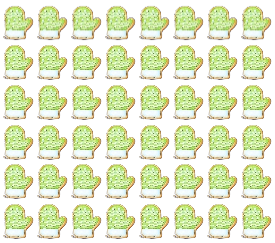

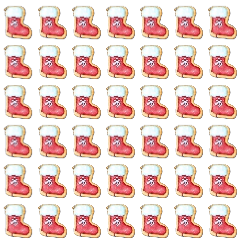

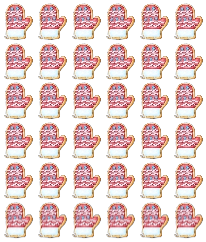

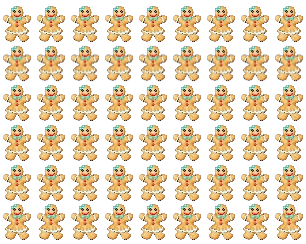

$7 \cdot 8 = 56$

$7 \cdot 9 = 63$

$6 \cdot 10 = 60$

$7 \cdot 7 = 49$

$6 \cdot 7 = 42$

$6 \cdot 8 = 48$

$6 \cdot 9 = 54$

$6 \cdot 6 = 36$

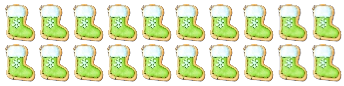

www.mathemonsterchen.de

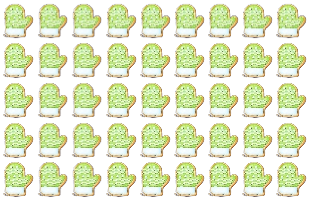

www.mathemonsterchen.de

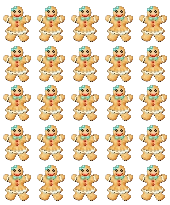

www.mathemonsterchen.de

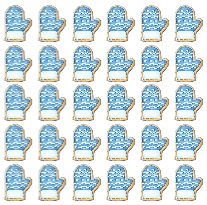

www.mathemonsterchen.de

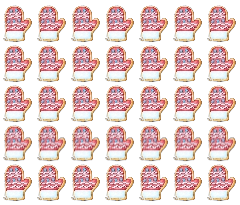

www.mathemonsterchen.de

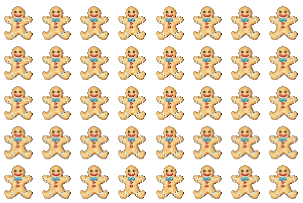

www.mathemonsterchen.de

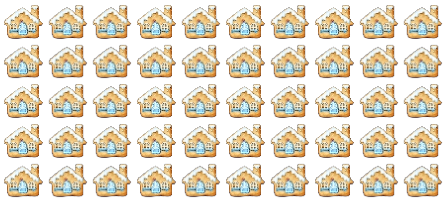

www.mathemonsterchen.de

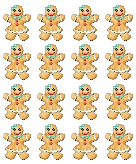

www.mathemonsterchen.de

$5 \cdot 9 = 45$

$2 \cdot 10 = 20$

$5 \cdot 6 = 30$

$5 \cdot 5 = 25$

$5 \cdot 8 = 40$

$5 \cdot 7 = 35$

$4 \cdot 4 = 16$

$5 \cdot 10 = 50$

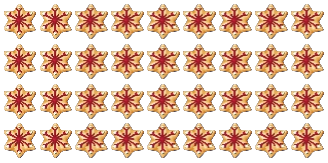

www.mathemonsterchen.de

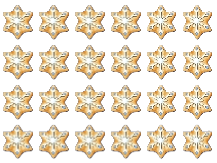

www.mathemonsterchen.de

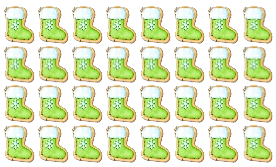

www.mathemonsterchen.de

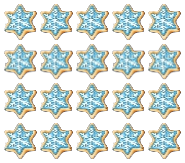

www.mathemonsterchen.de

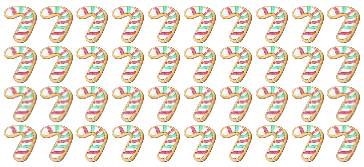

www.mathemonsterchen.de

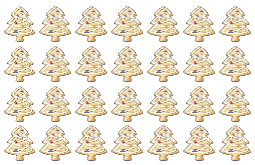

www.mathemonsterchen.de

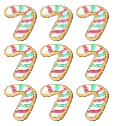

www.mathemonsterchen.de

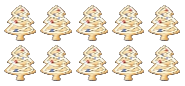

www.mathemonsterchen.de

$4 \cdot 6 = 24$

$4 \cdot 9 = 36$

$4 \cdot 5 = 20$

$4 \cdot 8 = 32$

$4 \cdot 7 = 28$

$4 \cdot 10 = 40$

$2 \cdot 5 = 10$

$3 \cdot 3 = 9$

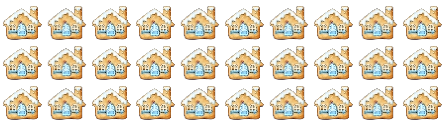

www.mathemonsterchen.de

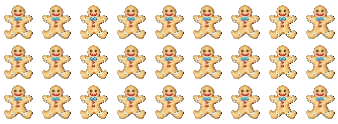

www.mathemonsterchen.de

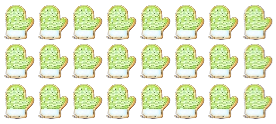

www.mathemonsterchen.de

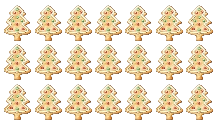

www.mathemonsterchen.de

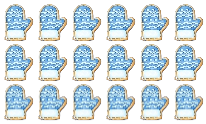

www.mathemonsterchen.de

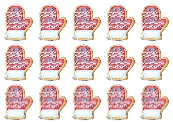

www.mathemonsterchen.de

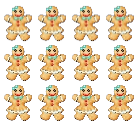

www.mathemonsterchen.de

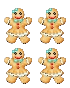

www.mathemonsterchen.de

$3 \cdot 9 = 27$

$3 \cdot 10 = 30$

$3 \cdot 7 = 21$

$3 \cdot 8 = 24$

$3 \cdot 5 = 15$

$3 \cdot 6 = 18$

$2 \cdot 2 = 4$

$3 \cdot 4 = 12$

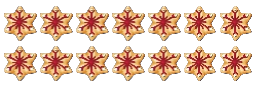

www.mathemonsterchen.de

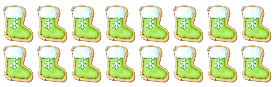

www.mathemonsterchen.de

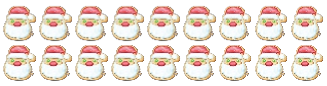

www.mathemonsterchen.de

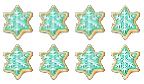

www.mathemonsterchen.de

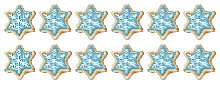

www.mathemonsterchen.de

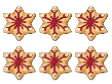

www.mathemonsterchen.de

www.mathemonsterchen.de

www.mathemonsterchen.de

$2 \cdot 8 = 16$

$2 \cdot 7 = 14$

$2 \cdot 4 = 8$

$2 \cdot 9 = 18$

$2 \cdot 3 = 6$

$2 \cdot 6 = 12$